Name _____

Sort by Grouping

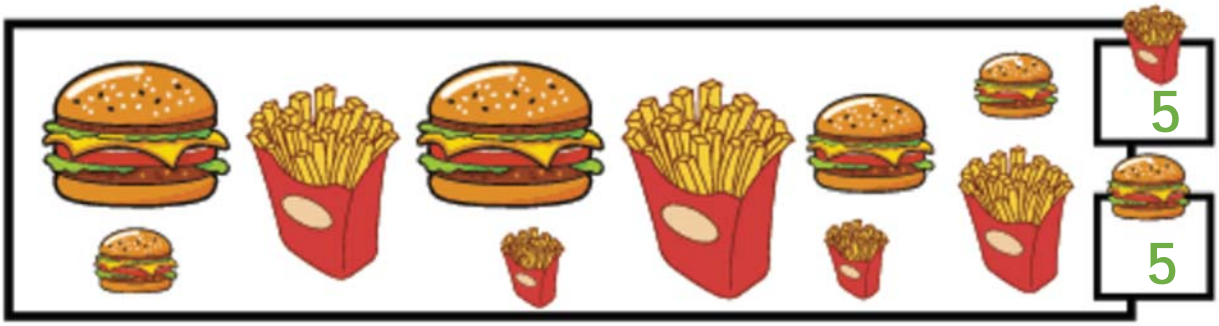

Count how many of each type there are?

5

5

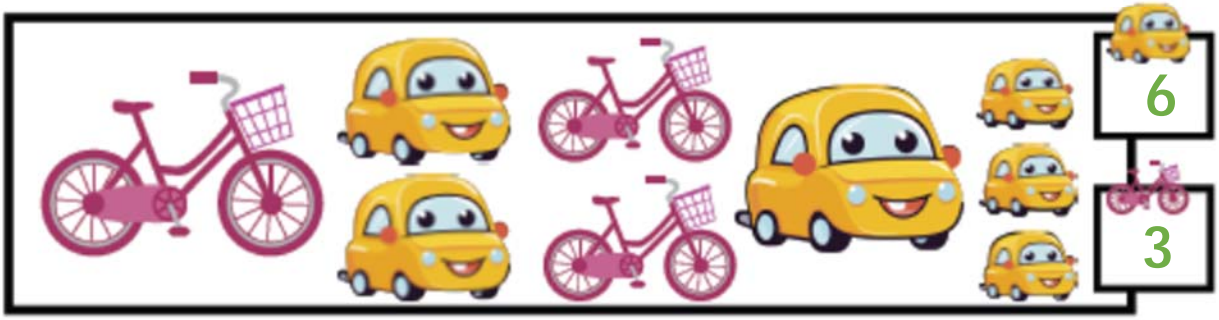

6

3

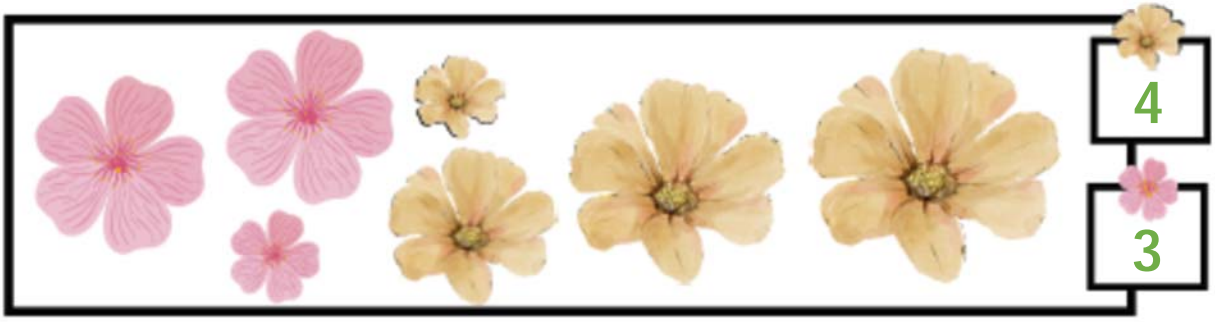

4

3

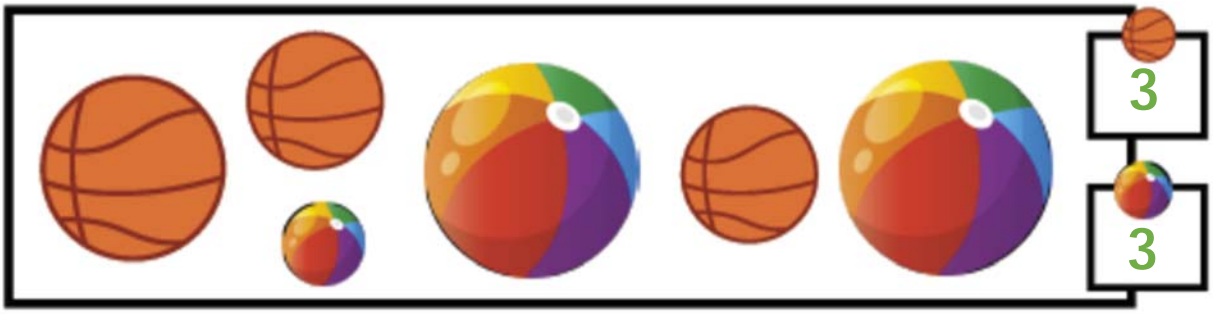

3

3

© ReadingDuck.com