Name _____

Let's Count Fruits

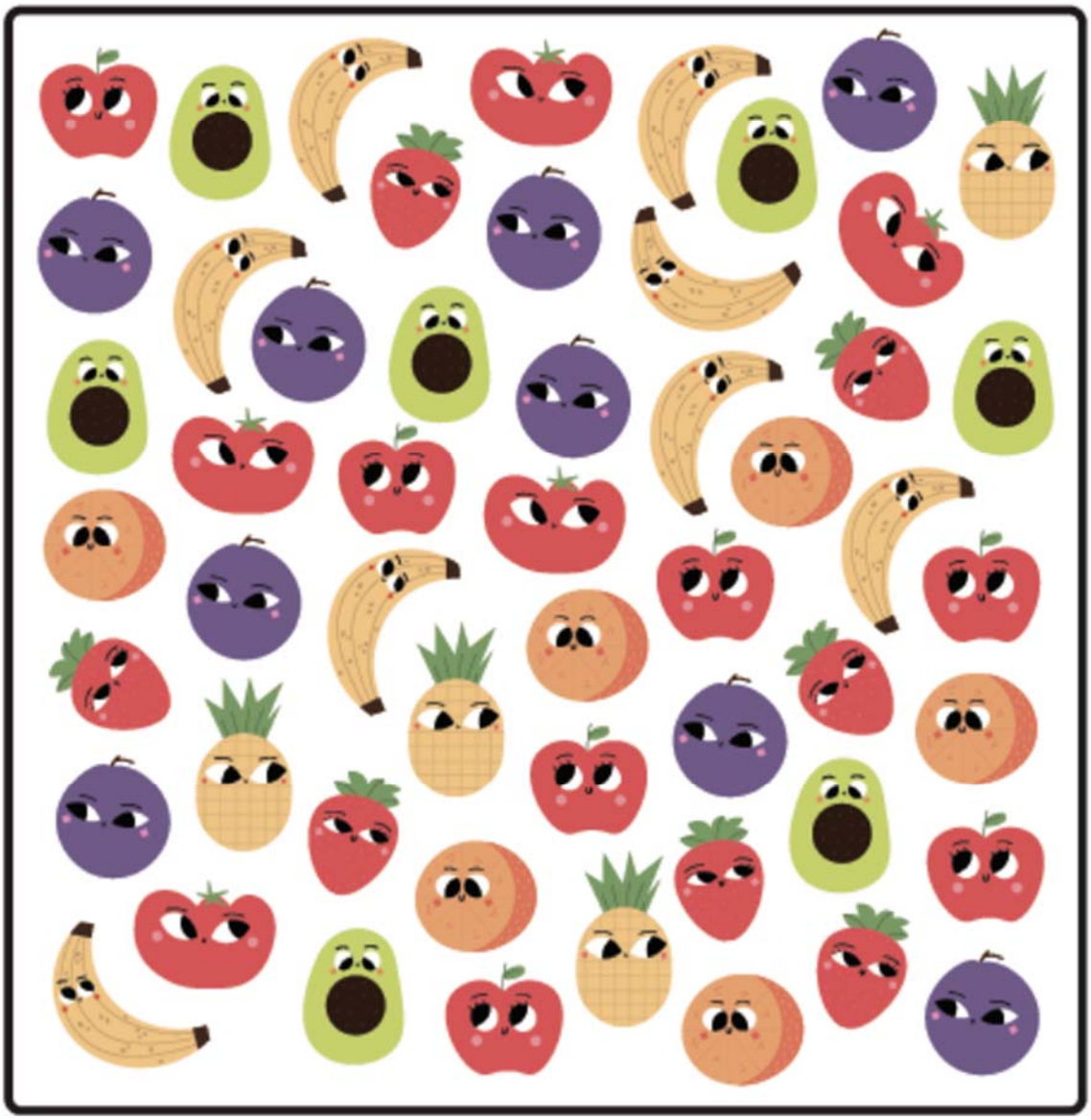

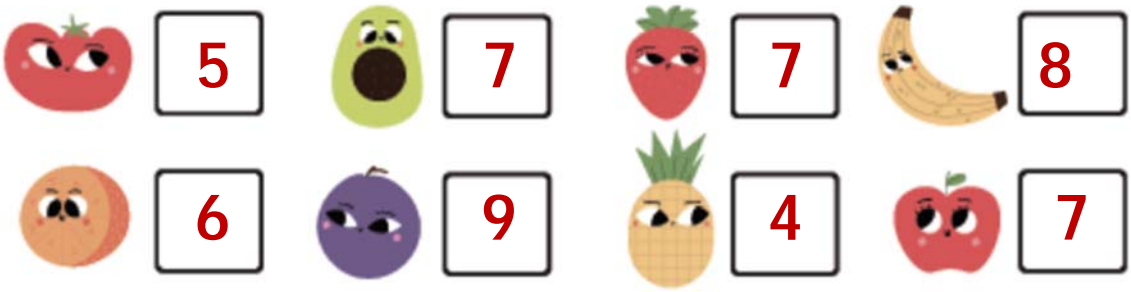

Count and write your answers in the chart below.

© ReadingDuck.com