Name _____

Geometric Robot Answer Key

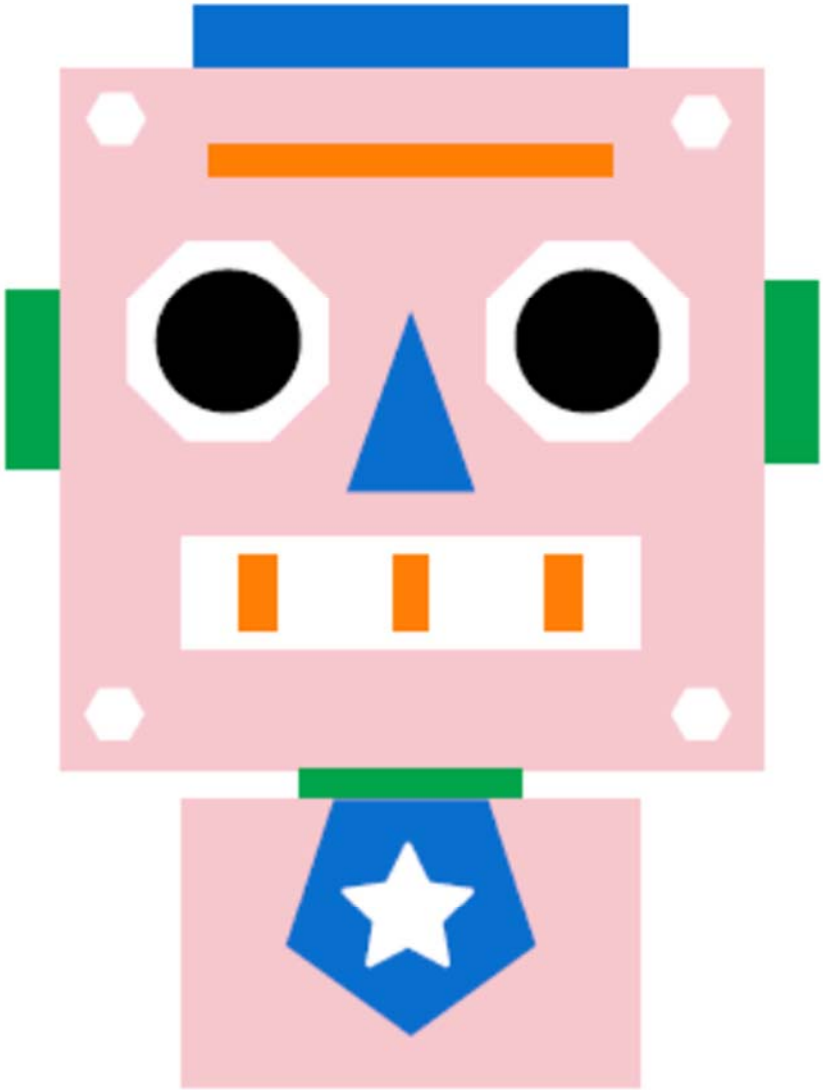

Count the geometric figures that are found on the robot. Enter the numbers below.

0	1	2	1	1	10	0	4	0	2

© ReadingDuck.com