Name _____

Energy

Look at the picture and circle the correct word.

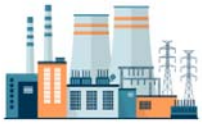	Coal	Power Plant	Electricity
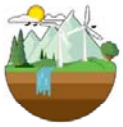	Wind Energy	Electricty	Circuit
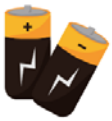	Watt	Battery	Fuel
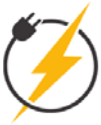	Fuel	Wind	Electricity
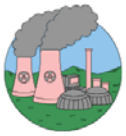	Light	Nuclear Energy	Battery
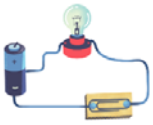	Circuit	Energy	Battery
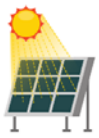	Solar Energy	Wind	Hydropower
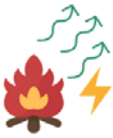	Watt	Thermal Energy	Circuit

© ReadingDuck.com