Name _____

FLIP-SLIDE-TURN

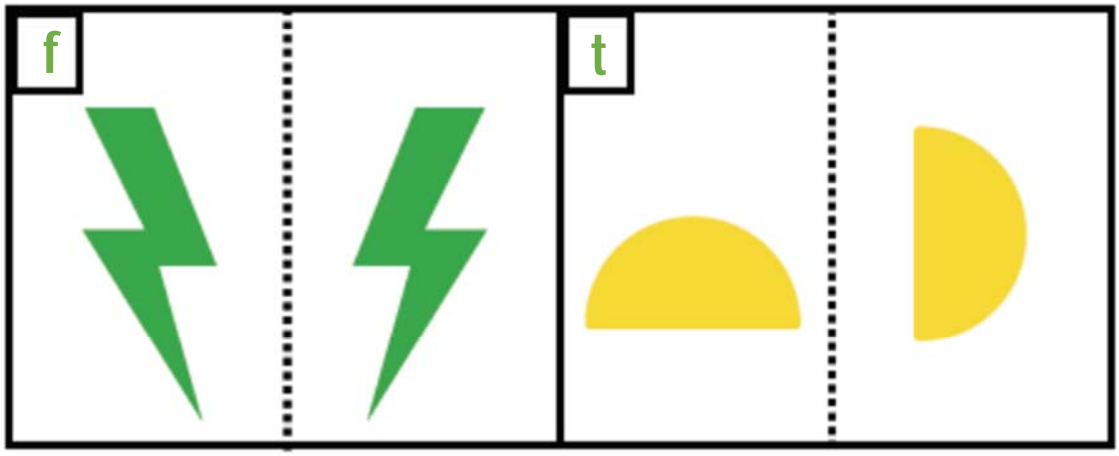

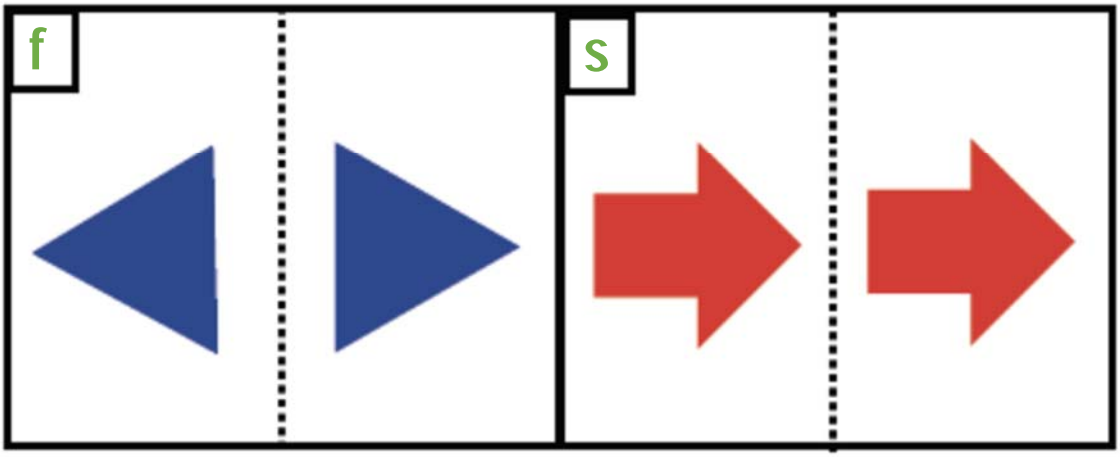

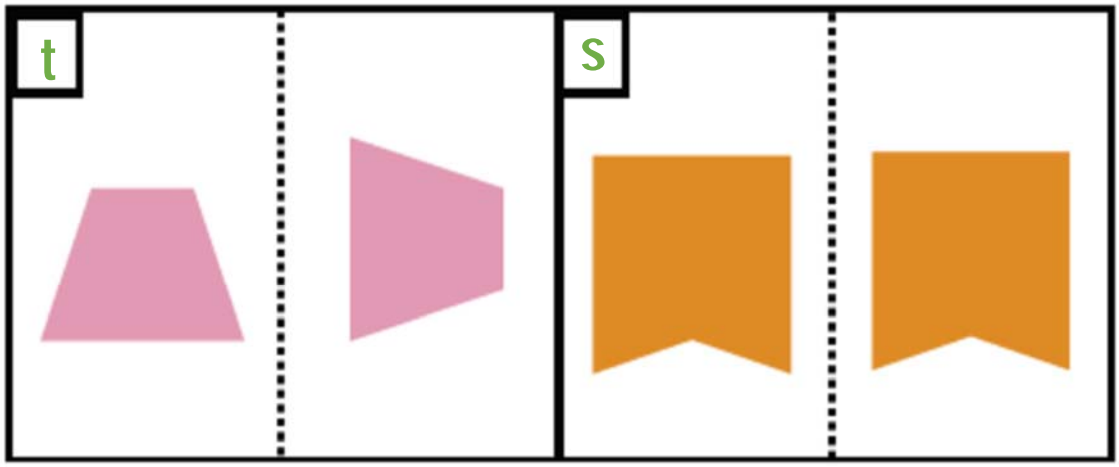

Tell how each figure was moved. Write f for flip, s for slide, or t for turn in the given box.

© ReadingDuck.com